Math

- **money**

A. Estimate. Then find the exact amount and draw the fewest bills and coins to show each amount.

1.

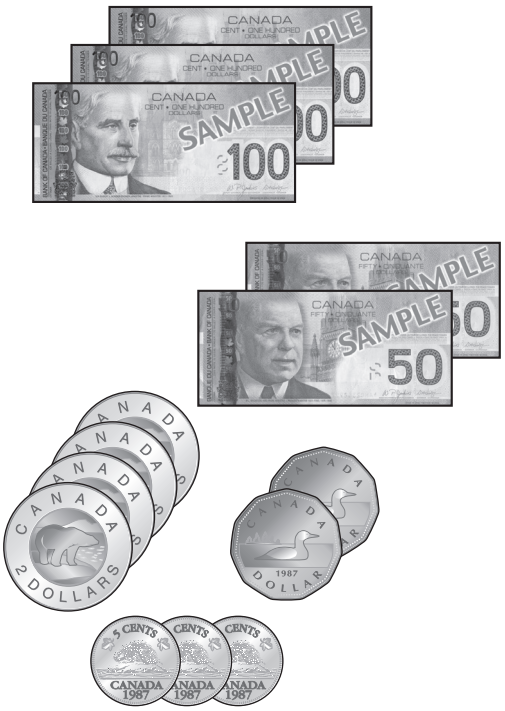

Estimate: _____

Amount: _____

2.

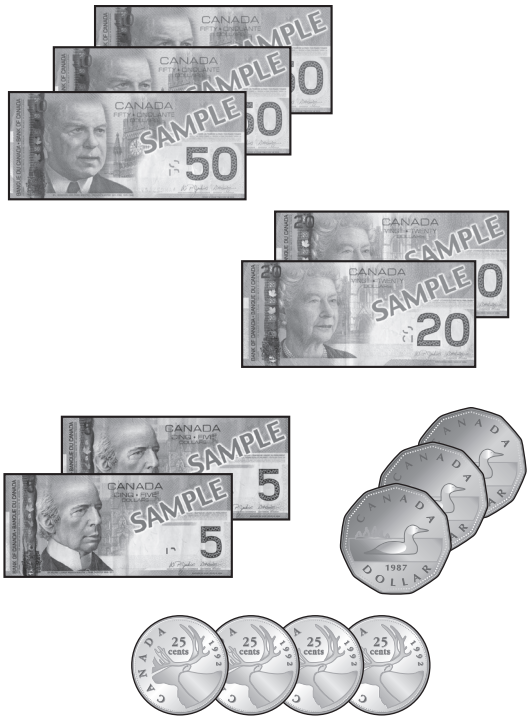

Estimate: _____

Amount: _____

B. Find the descriptions that match the given amounts. Write the letters.

A 2 $20 bills, 1 $5 bill, 1 toonie, and 2 quarters

B 2 $20 bills, 3 toonies, and 5 dimes

C 1 $50 bill, 5 quarters, and 6 nickels

D 1 $50 bill, 1 loonie, and 1 quarter

( ) **$47.50**

( ) **$51.25**

C. Find the fewest coins and bills needed to make the correct change for each purchase.

1.

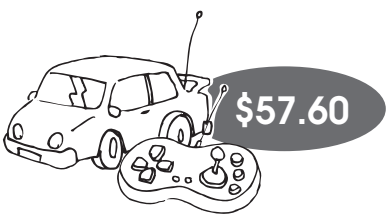

Paid: $60

2.

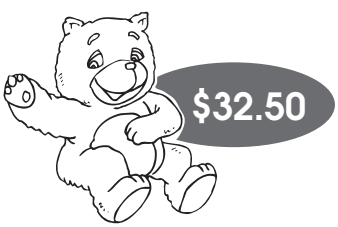

Paid: $40

3.

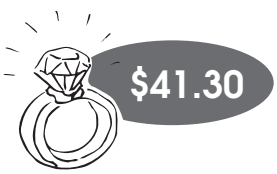

Paid: $100

Change:

1. _____

_____

2. _____

_____

3. _____

_____

Math

- **money**

A. Estimate. Then find the exact amount and draw the fewest bills and coins to show each amount.

1.

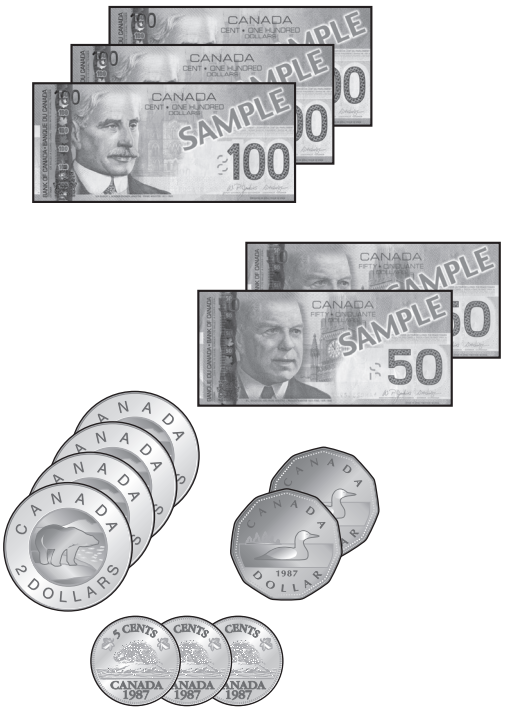

Estimate: (Individual estimate)

Amount: $410.15

$100
$100
$100
$100
$10

10¢
5¢

2.

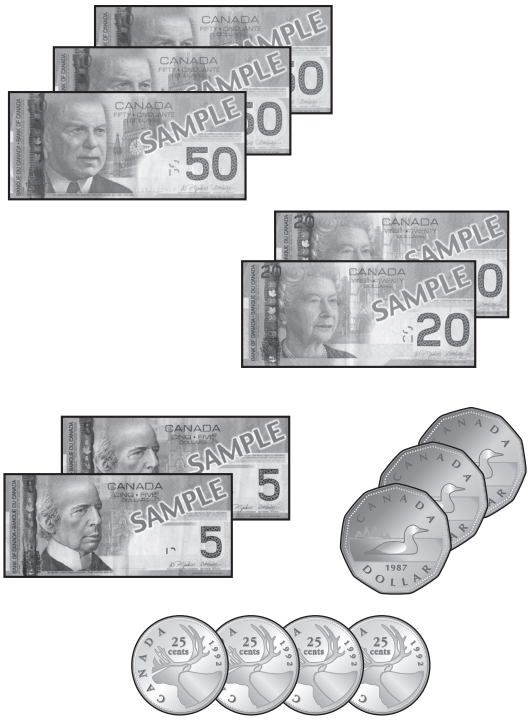

Estimate: (Individual estimate)

Amount: $204

$100
$100

$2
$2

B. Find the descriptions that match the given amounts. Write the letters.

A 2 $20 bills, 1 $5 bill, 1 toonie, and 2 quarters

B 2 $20 bills, 3 toonies, and 5 dimes

C 1 $50 bill, 5 quarters, and 6 nickels

D 1 $50 bill, 1 loonie, and 1 quarter

A $47.50

D $51.25

C. Find the fewest coins and bills needed to make the correct change for each purchase.

1.

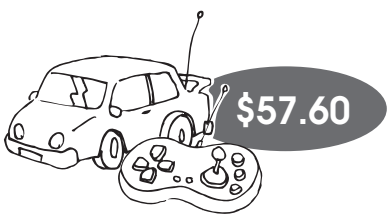

Paid: $60

2.

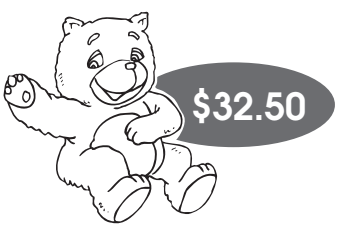

Paid: $40

3.

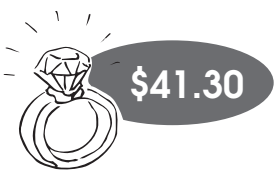

Paid: $100

Change:

1. 1 toonie, 1 quarter, 1 dime, and 1 nickel

2. 1 $5 bill, 1 toonie, and 2 quarters

3. 1 $50 bill, 1 $5 bill, 1 toonie, 1 loonie, 2 quarters, and 2 dimes