Math

- **money**

A. Find each amount. Then draw the fewest bills and coins for each.

A

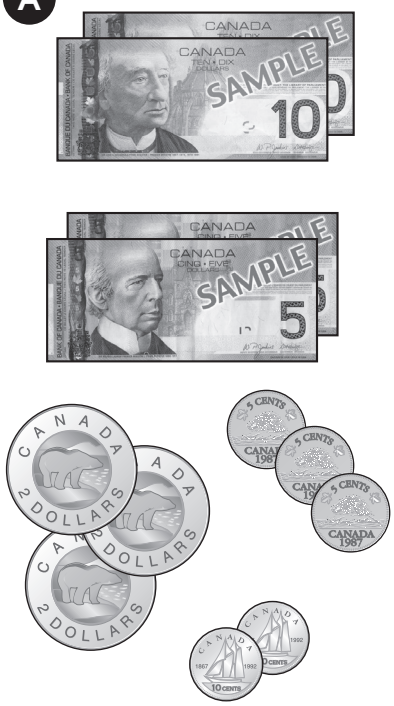

B

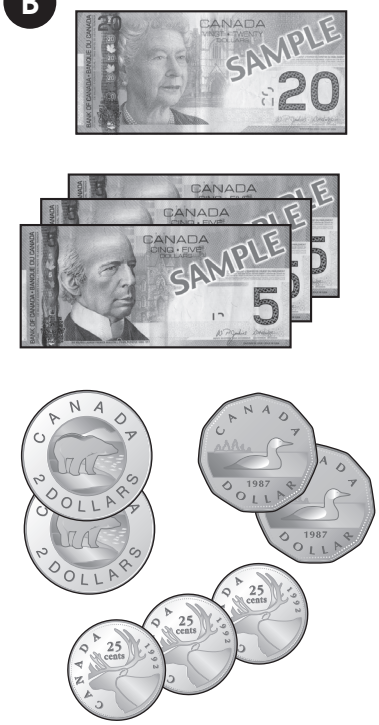

C

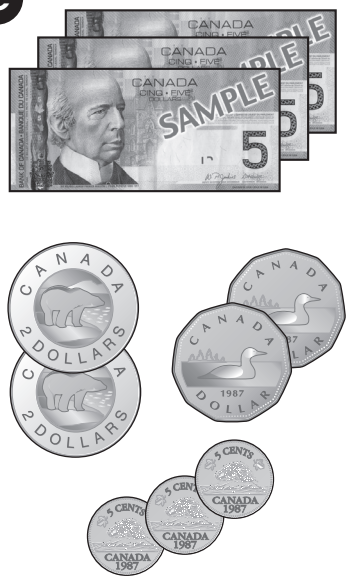

Fewest Bills and Coins:

A $

B $

C $

B. Look at the price of each item and how much is paid for it. Then draw the fewest bills and coins for change.

1. **Paid**

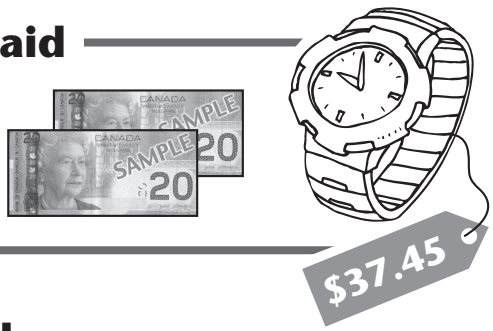

Change:

2. **Paid**

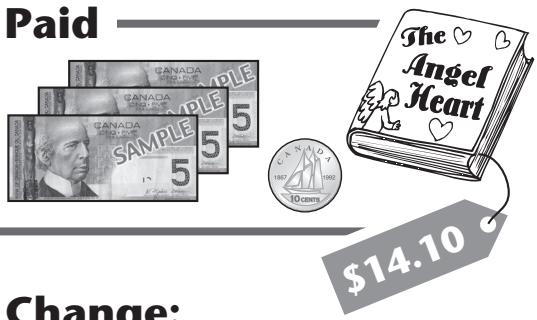

Change:

3. **Paid**

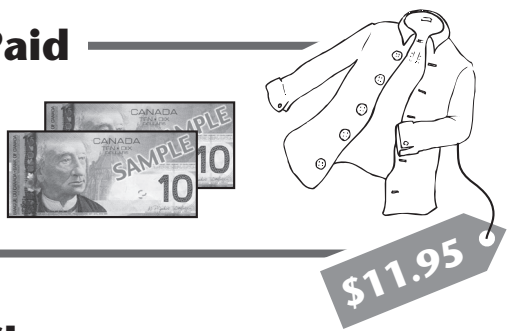

Change:

4. **Paid**

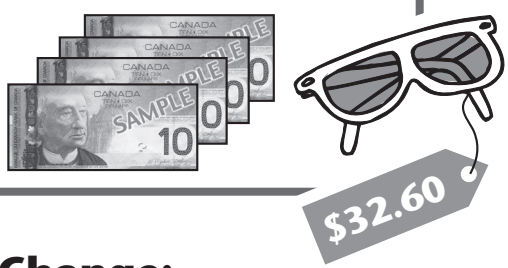

Change:

Math

- money

A. Find each amount. Then draw the fewest bills and coins for each.

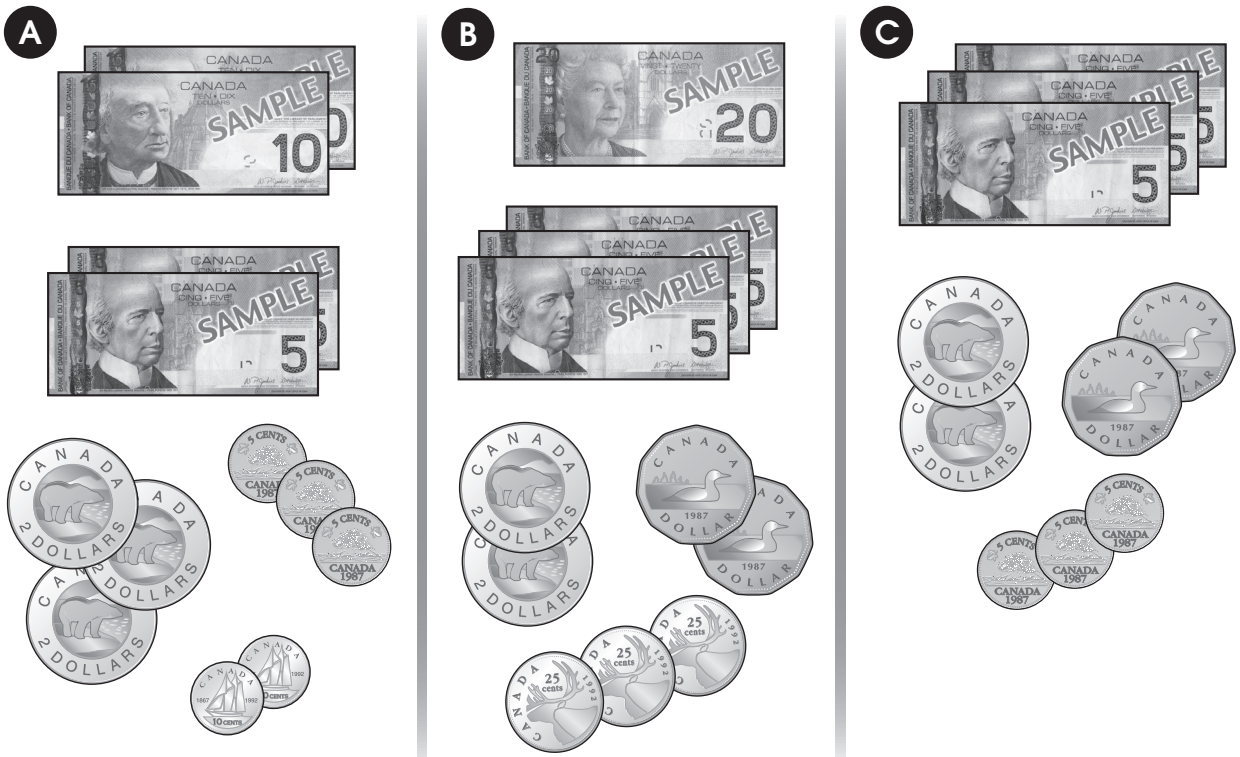

Fewest Bills and Coins:

A $ 36.35

$ 10
$ 10
$ 10
$ 5

$ 1 25 ¢ 10 ¢

B $ 41.75

$ 20
$ 20

$ 1
25 ¢ 25 ¢ 25 ¢

C $ 21.15

$ 20

$ 1
10 ¢ 5 ¢

B. Look at the price of each item and how much is paid for it. Then draw the fewest bills and coins for change.

1.

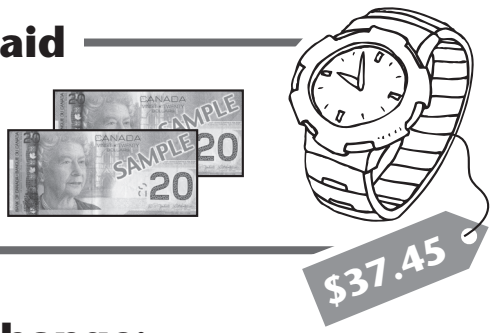

Paid

Change:

$ 2 25¢ 25¢ 5¢

2.

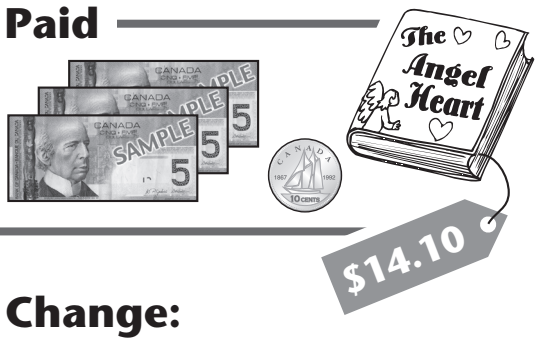

Paid

Change:

$ 1

3.

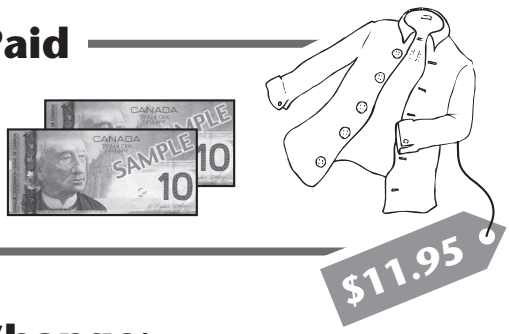

Paid

Change:

$ 5 $ 2 $ 1 5¢

4.

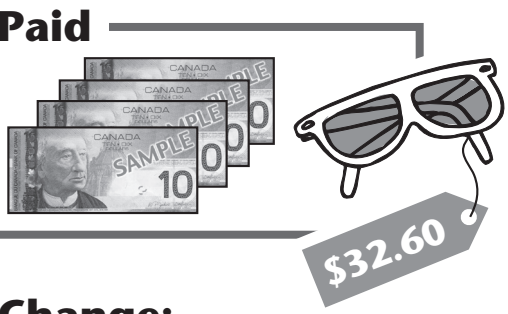

Paid

Change:

$ 5 $ 2

25¢ 10¢ 5¢