

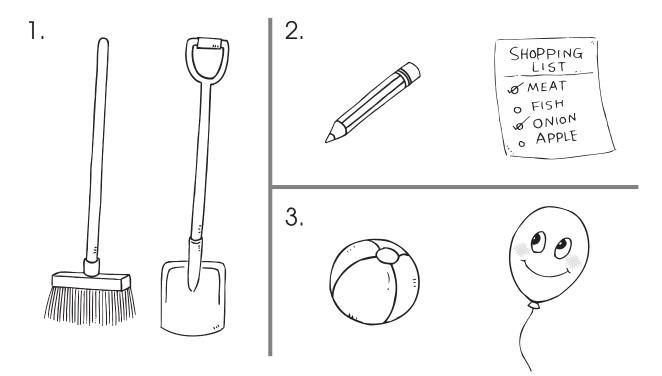
• mass

PO \$

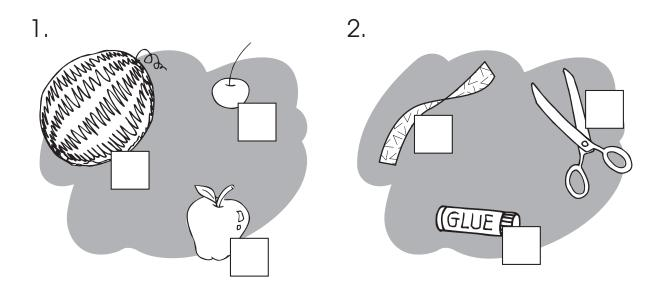
Math

× km²


A. Circle the heavier object in each pair.



B. Put the objects in order from lightest to heaviest. Write 1 to 3.



C. Choose the object that makes each picture true. Write the letter in the circle.

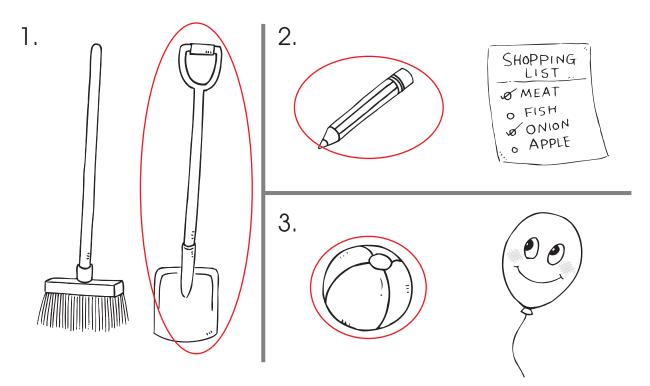




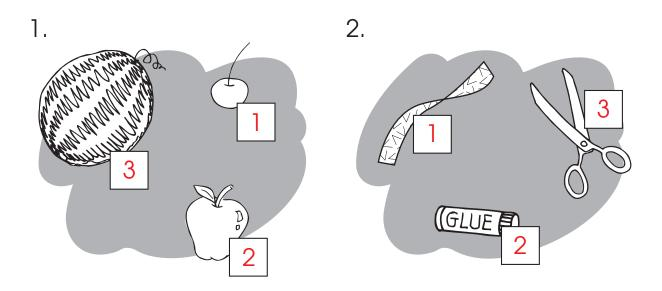


• mass

A. Circle the heavier object in each pair.




B. Put the objects in order from lightest to heaviest. Write 1 to 3.





Math

C. Choose the object that makes each picture true. Write the letter in the circle.



2