- **time**

A. Check the correct time.

1.

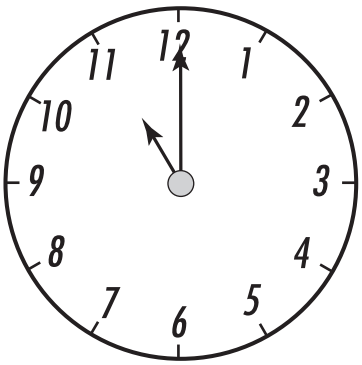

(A) 3 o'clock

(B) 11 o'clock

2.

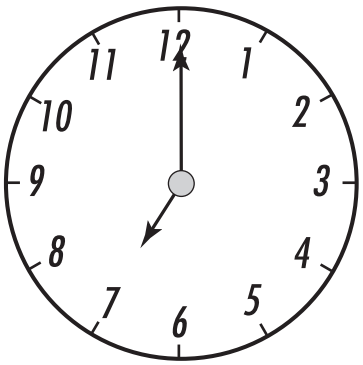

(A) 7 o'clock

(B) 8 o'clock

B. Write the time and fill in the blank with the correct word.

1.

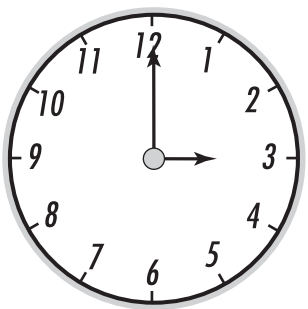

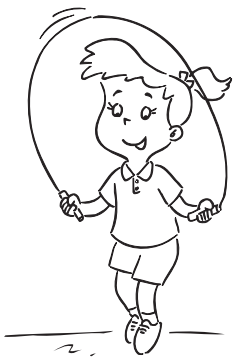

_____ o'clock

_____

morning/afternoon/night

2.

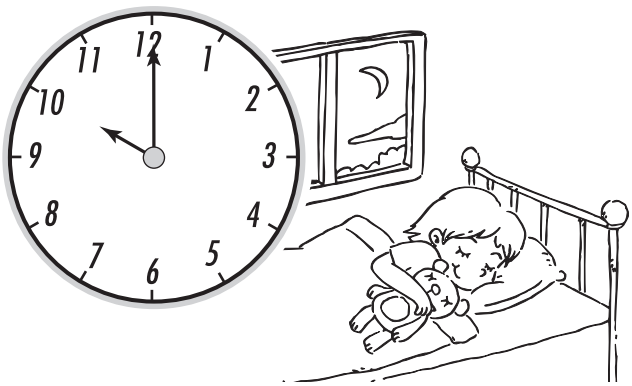

_____ o'clock

_____

morning/afternoon/night

C. Draw the clock hands.

1.

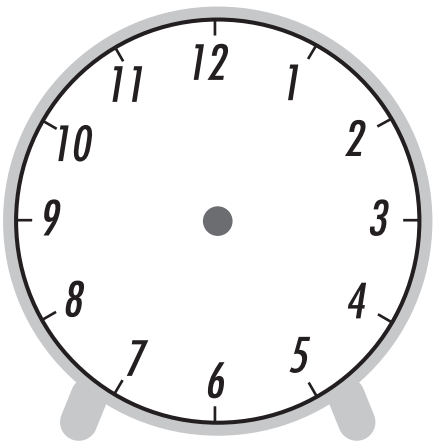

1 o'clock

2.

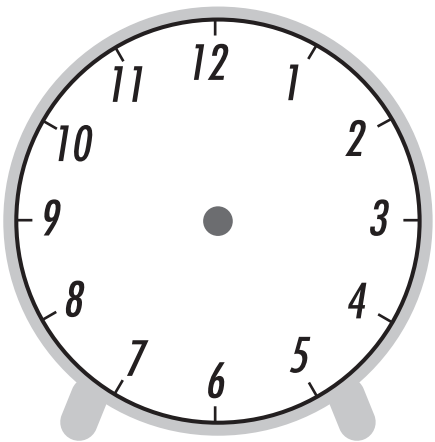

5 o'clock

3.

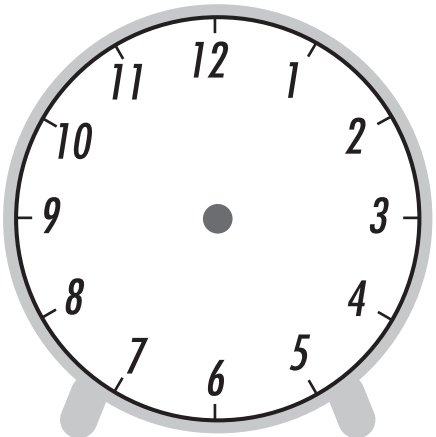

9 o'clock

4.

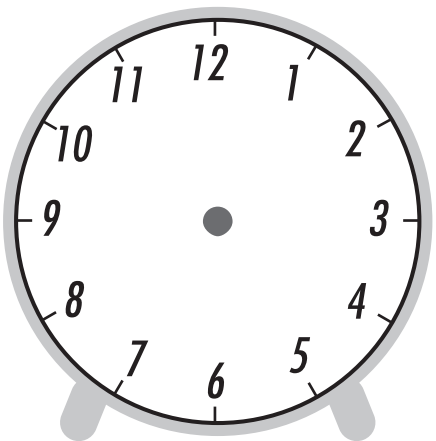

6 o'clock

5.

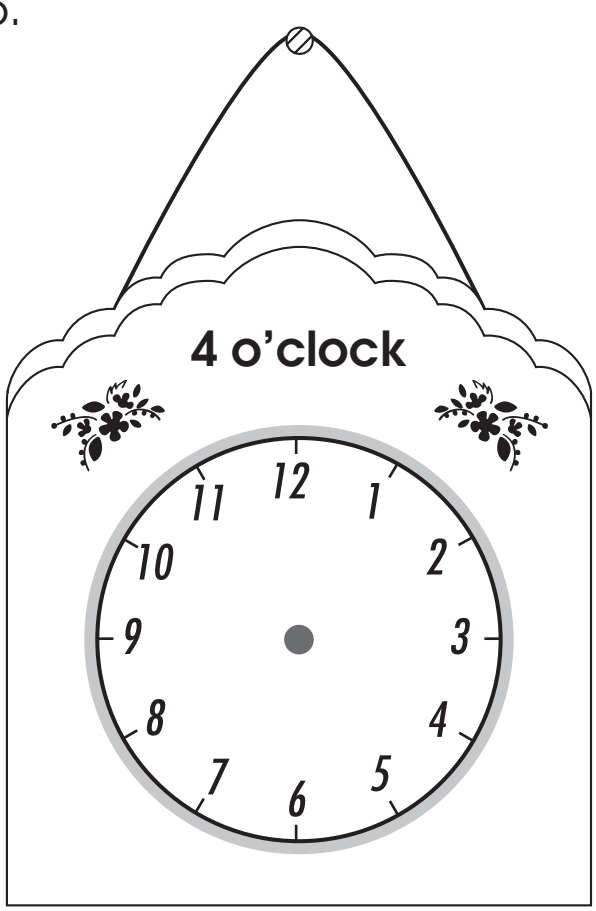

- time

A. Check the correct time.

1.

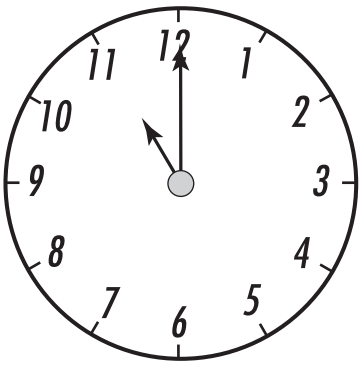

(A) 3 o'clock

(B) ✔ 11 o'clock

2.

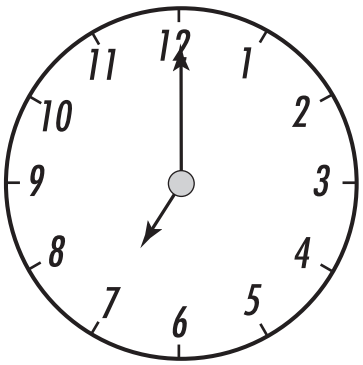

(A) ✔ 7 o'clock

(B) 8 o'clock

B. Write the time and fill in the blank with the correct word.

1.

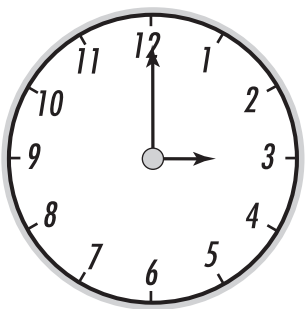

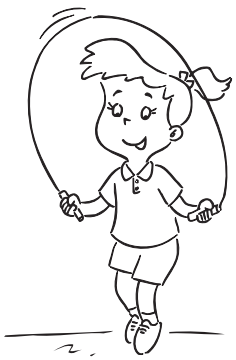

3 o'clock

afternoon

morning/afternoon/night

2.

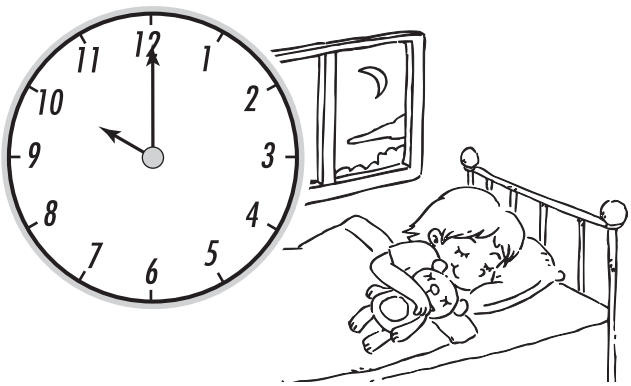

10 o'clock

night

morning/afternoon/night

C. Draw the clock hands.

1.

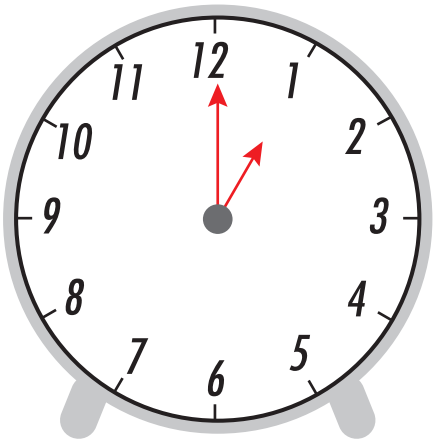

1 o'clock

2.

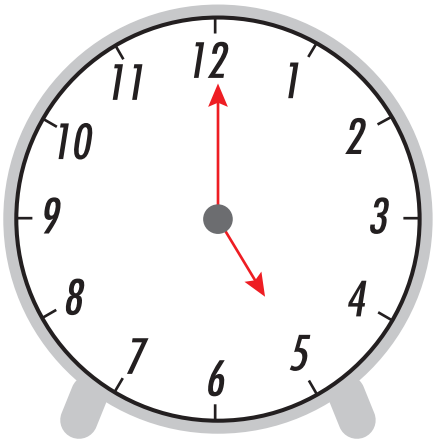

5 o'clock

3.

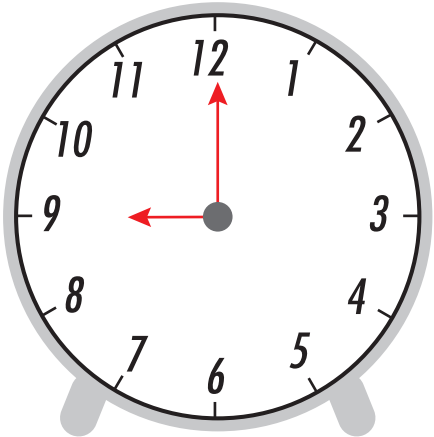

9 o'clock

4.

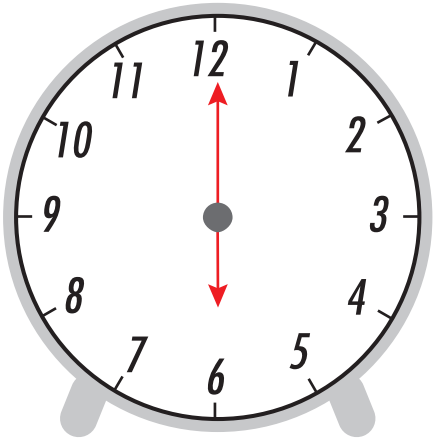

6 o'clock

5.

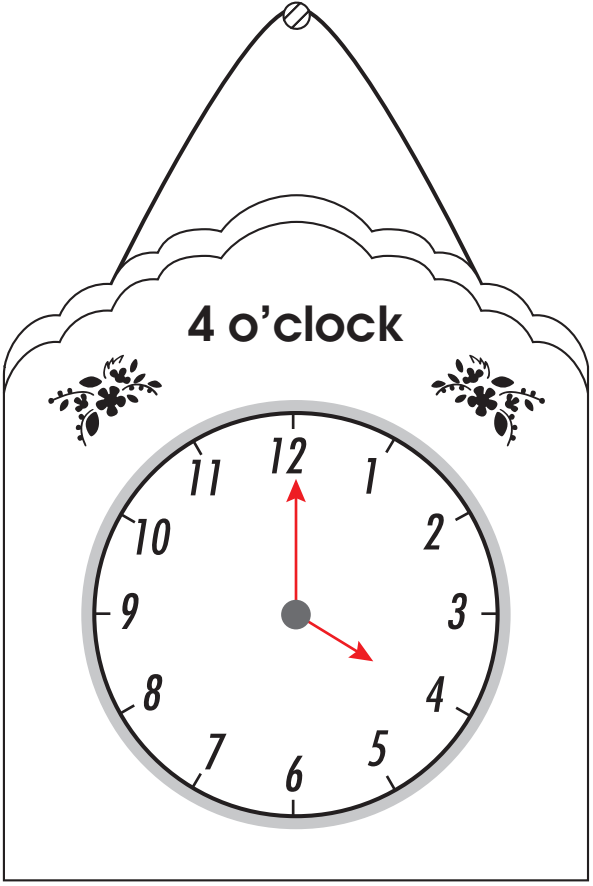

4 o'clock